9Ia/7 Types of energy 3

Name _____ Class _____

1 Look at the pictures below. For each one decide which types of energy are being used or produced. Put a tick in the correct columns. There will be more than one tick for each.

	Stored energy			Energy in action				
	Strain	Gravitational potential	Chemical	Heat	Light	Sound	Kinetic	Electrical
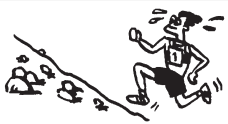								
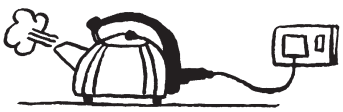								
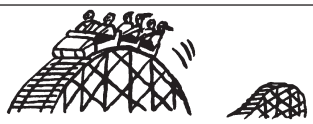								
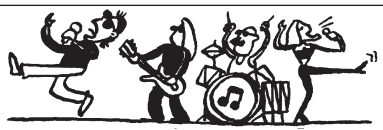								
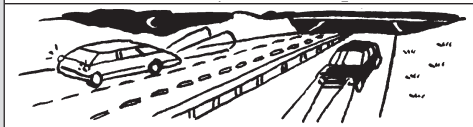								
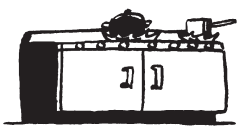								

2 Which situation has the most different energy forms?

_____

knowledge

 © Pearson Education Limited 2002